Tens and ones

How many tens and ones do you see?

tens	ones	tens	ones	tens	ones
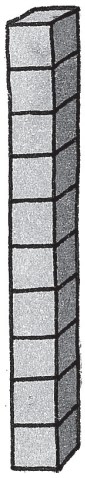	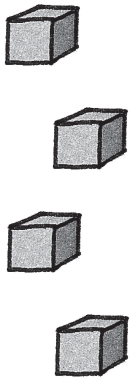	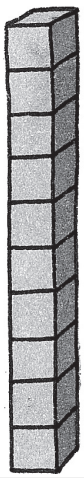	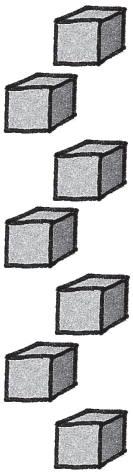	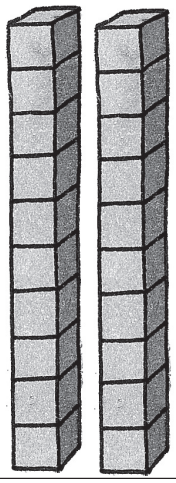	
1	4				

14

Draw the tens and ones.

tens	ones	tens	ones	tens	ones
1	9	1	5		3

19

© Dorling Kindersley Limited [2010]

Tens and ones

How many tens and ones do you see?

tens	ones	tens	ones	tens	ones
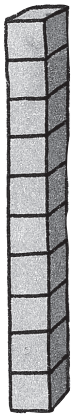	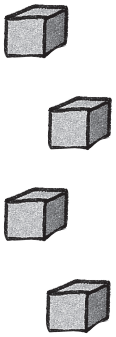	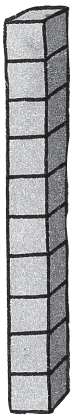	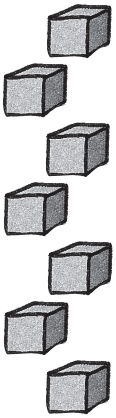	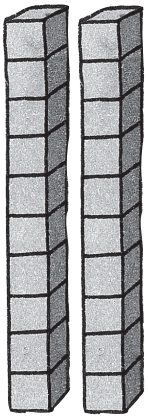	
1	4	1	7	2	0

14 17 20

Draw the tens and ones.

tens	ones	tens	ones	tens	ones
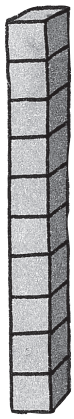	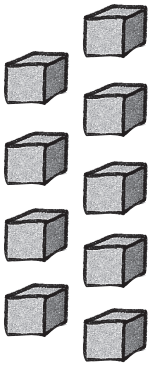	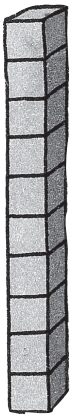	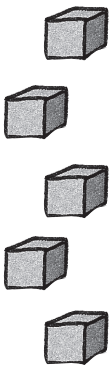		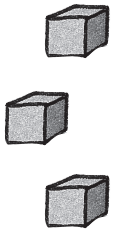
1	9	1	5		3

19 15 3

Make sure that children understand that the *1* in *14* stands for 1 ten, but the *1* in 41 represents 1 one.

© Dorling Kindersley Limited [2010]