More than or less than?

Fill in the apples and numbers that make each sentence true.

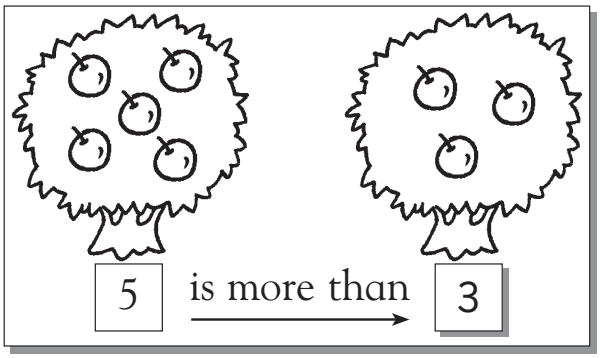

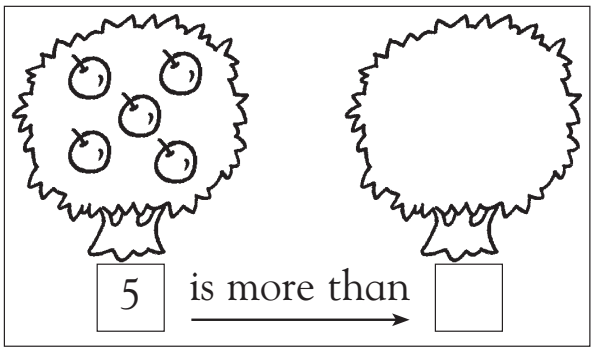

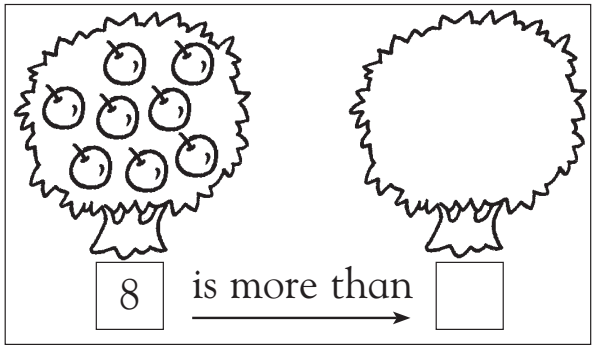

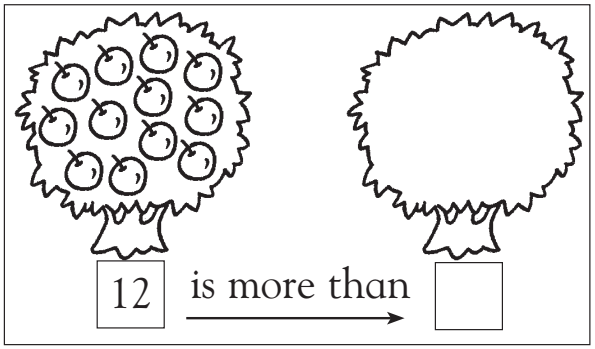

Fill in the flowers and numbers that make each sentence true.

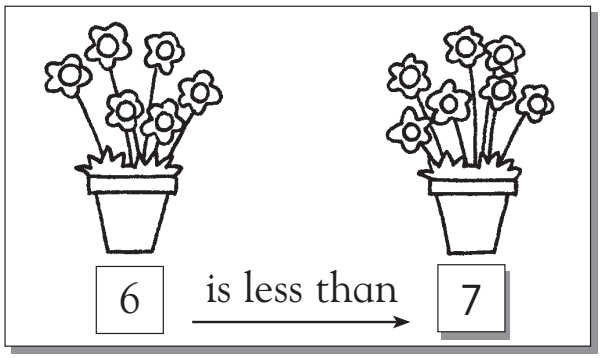

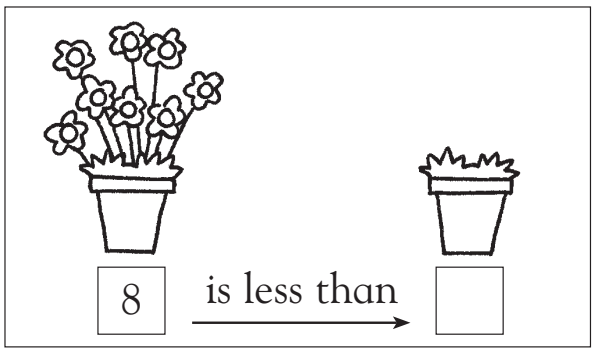

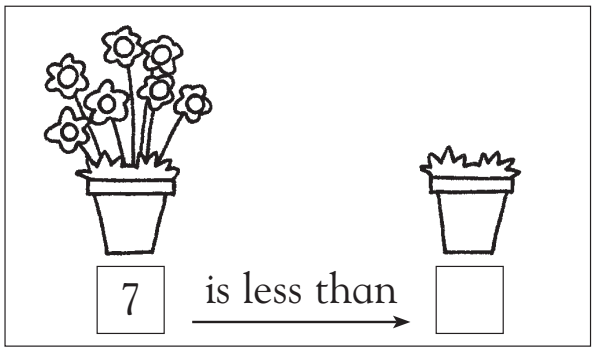

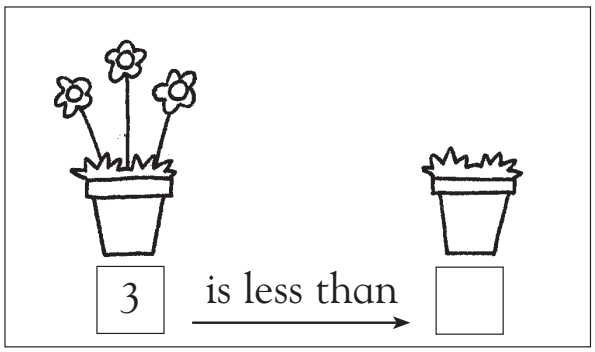

© Dorling Kindersley Limited [2010]

More than or less than?

Fill in the apples and numbers that make each sentence true.

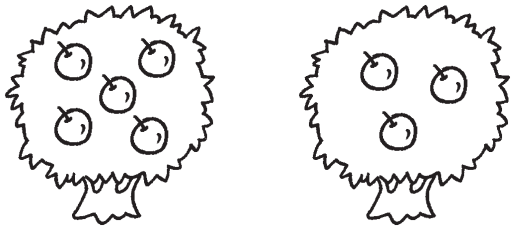

5 is more than 3

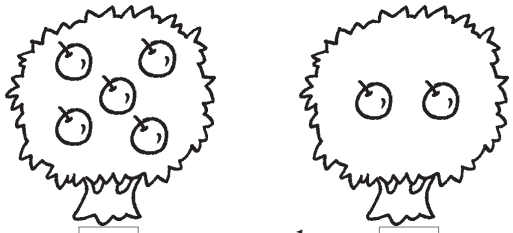

5 is more than 2

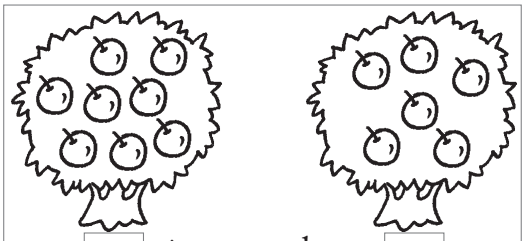

8 is more than 6

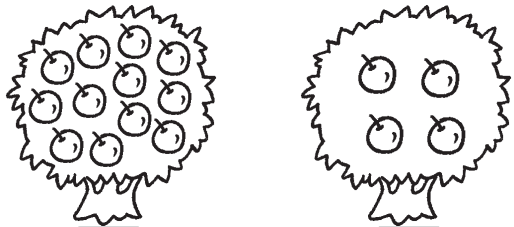

12 is more than 4

Fill in the flowers and numbers to make each sentence true.

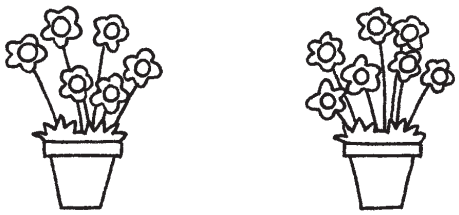

6 is less than 7

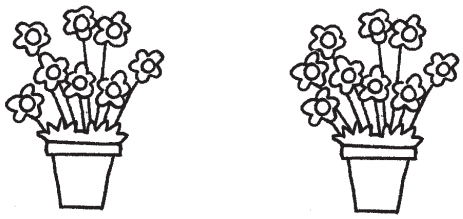

8 is less than 9

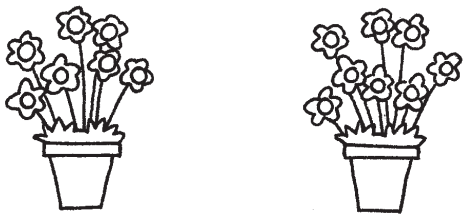

7 is less than 8

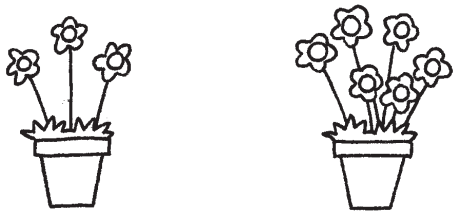

3 is less than 6

Children's answers will vary. Make sure that the number of objects drawn matches the numeral written in the box and that the number sentence is valid.

© Dorling Kindersley Limited [2010]